Surname	Centre Number	Candidate Number
Other Names		0

GCSE

4232/02

GEOGRAPHY

(Specification A)
HIGHER TIER
UNIT 2: Options Geography

A.M. THURSDAY, 22 May 2014

1 hour 15 minutes

	For Examiner's use only			
	Theme	**Maximum Mark**	**SPaG**	**Mark Awarded**
Section A	**7.**	**20**	**4**	
	8.	**20**	**4**	
	9.	**20**	**4**	
Section B	**10.**	**20**	**4**	
	11.	**20**	**4**	
	12.	**20**	**4**	
	Total	**60**	**12**	

4232
020001

INSTRUCTIONS TO CANDIDATES

Use black ink or black ball-point pen.

Write your name, centre number and candidate number in the spaces at the top of this page.

Answer **one** question from Section A, **one** from Section B and **one other**.

Answer **no more** than **three** questions.

Write your answers in the spaces provided in this booklet. Where the space is not sufficient for your answer, continue the answer at the back of the book, taking care to number the continuation correctly.

INFORMATION FOR CANDIDATES

The number of marks is given in brackets at the end of each question or part-question.

You are reminded that assessment will take into account the quality of written communication used in your answers that involve extended writing.

In addition, your ability to spell, punctuate and use grammar accurately will be assessed in your answer to the last sub-question of each theme.

© WJEC CBAC Ltd.

Examiner only

SECTION A - PHYSICAL OPTIONS

Answer at least **one** *question from this section, but no more than* **two**.

Theme 7 – Our Changing Coastline

1.

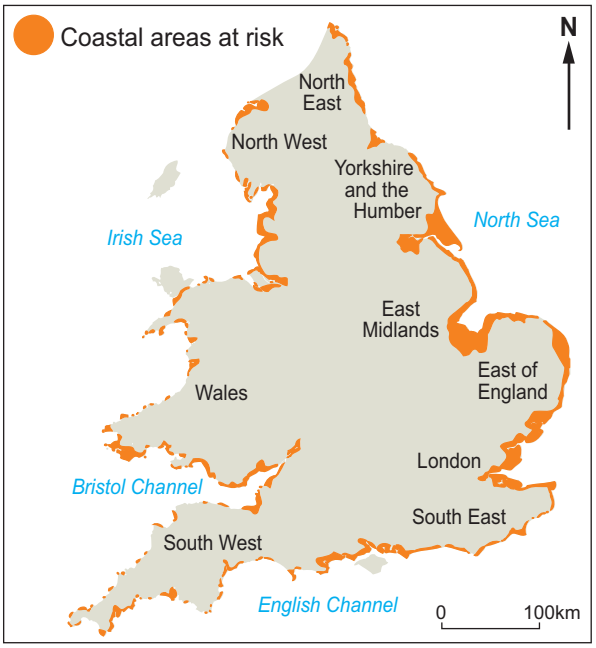

(a) Study the map below which shows coastal areas at risk of a 2 metre rise in sea level.

Coastal areas of Wales and England at risk of a 2 metre rise in sea levels

(i) Describe the locations of the coastal areas most at risk in England and Wales. [2]

.....

.....

Examiner only

(ii)

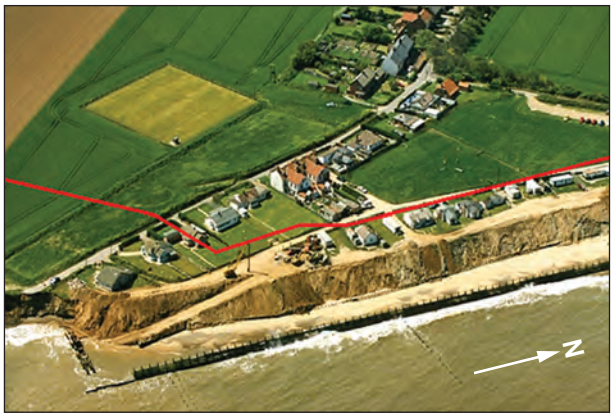

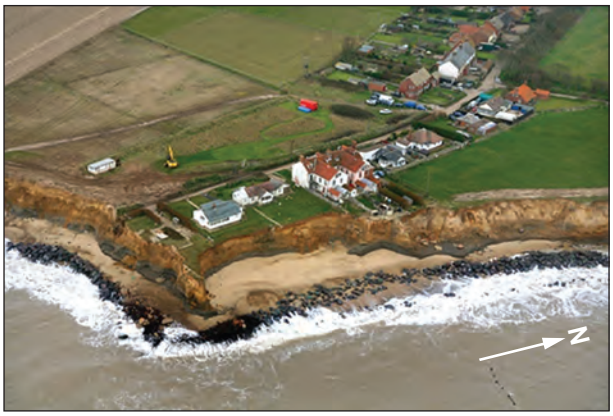

Study the pair of photographs below. They show the coastline at Happisburgh, Norfolk, a coastline that is eroding rapidly.

The coastline at Happisburgh, Norfolk in 1988

Coastline 2009

0 100m
approx scale

The coastline at Happisburgh, Norfolk in 2009

Use the photographic evidence to compare the coastline in 2009 with that in 1988. [4]

.....

.....

.....

.....

.....

.....

.....

.....

4232 020003

Examiner only

(b) Describe how landforms affect the lives of people living along the coast. Use examples at named place(s) to support your answer. [6]

.....

.....

.....

.....

.....

.....

.....

.....

.....

.....

.....

.....

.....

.....

.....

Examiner only

(c) Explain why named processes lead to the formation of coastal spits. [8 + 4]

Marks for spelling, punctuation and the accurate use of grammar are allocated to this question.

8	4

4232 020005

Examiner only

Theme 8 – Weather and Climate

2.

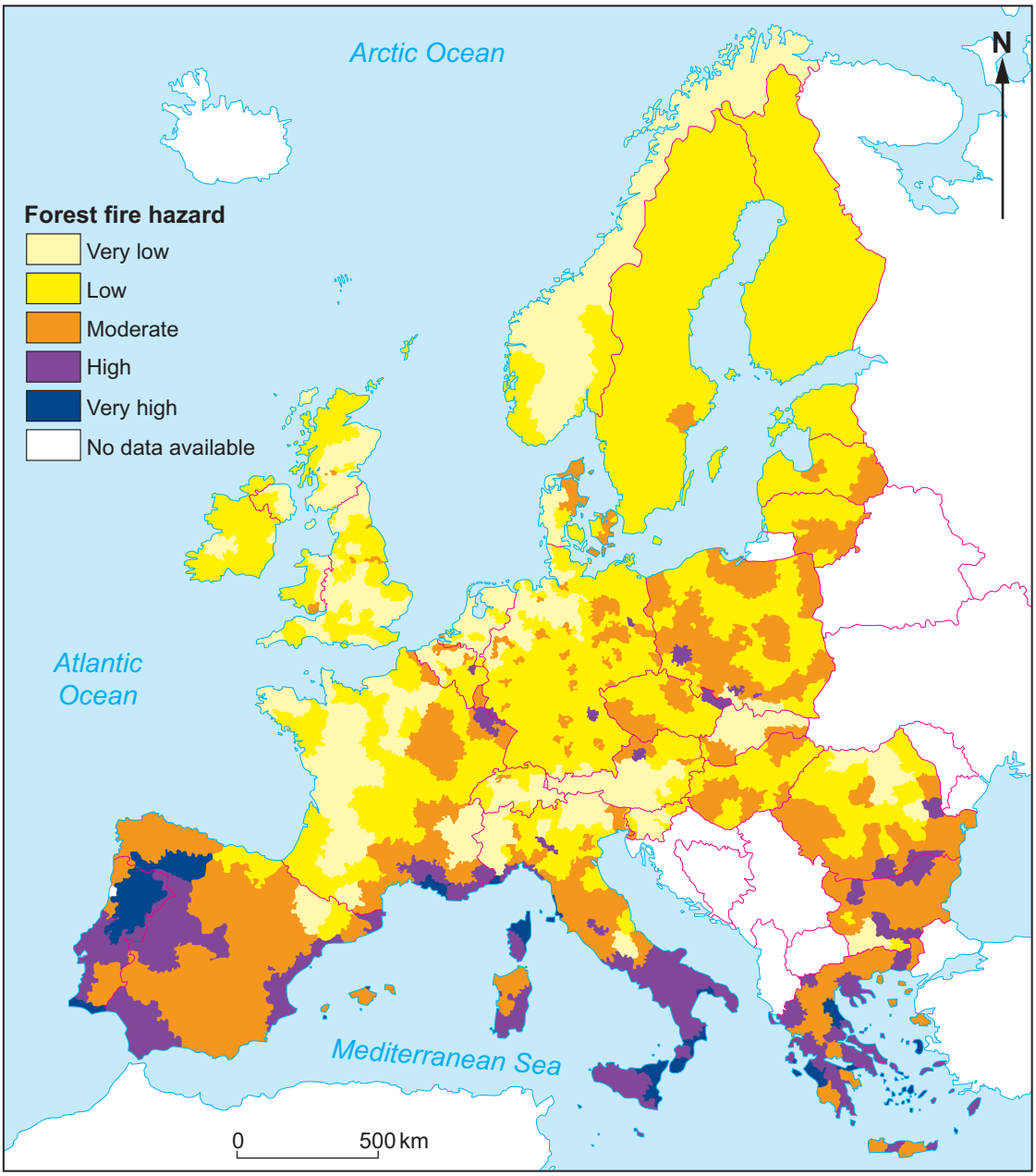

(a) The map shows the likely occurrence of forest fires as a natural hazard in Europe.

(i) Describe the distribution of areas of Europe that have a high risk of forest fires. [2]

.....

.....

Examiner only

(ii)

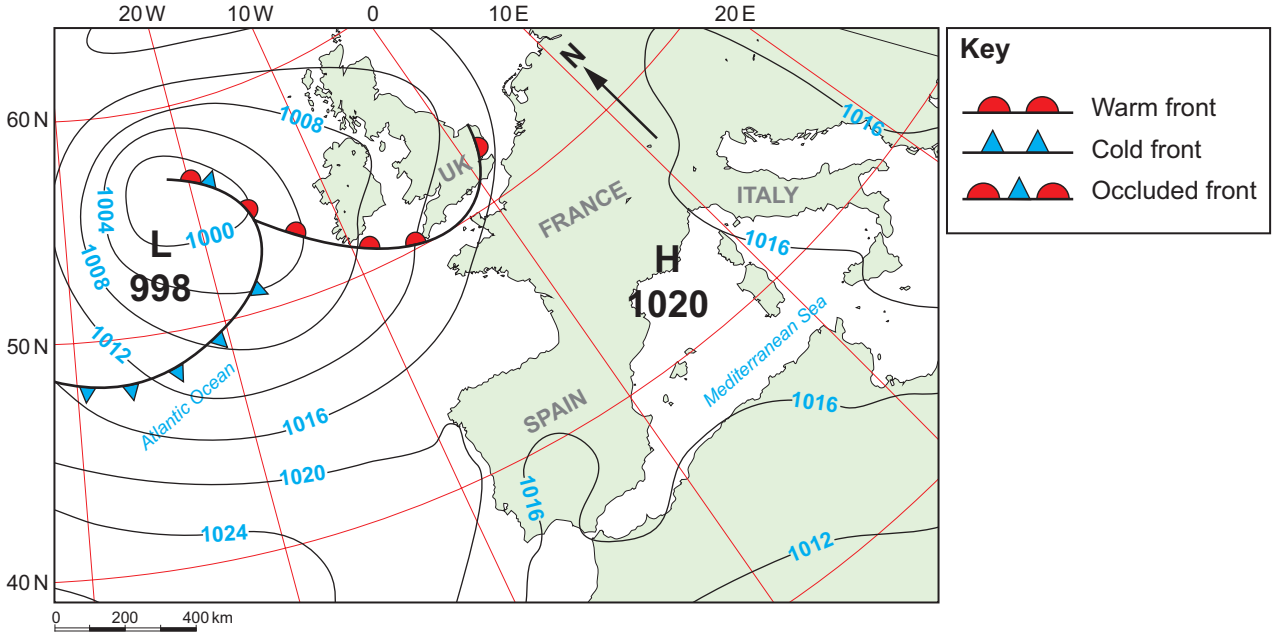

The weather map shows different air pressure systems over Europe in summer 2012.

Annotate the map to explain how different pressure systems can lead to differences in the amount of forest fires between the UK and other parts of Europe. [4]

4232 020007

Examiner only

(b) The table below shows the estimated cost in US$ of a tropical storm hitting New York in the United States.

		Cost of the damage		
Storm Type	**Wind Speed (km/h)**	**Storm Centre over City**	**Storm Centre 50 miles away**	**Storm Centre 100 miles away**
Tropical Storm	61 – 118	Up to 2 billion $	575 million $	130 million $
Category 1 Hurricane	119 – 153	Up to 23 billion $	6 billion $	1 billion $
Category 2 Hurricane	154 – 177	Up to 93 billion $	25 billion $	5 billion $
Category 3 Hurricane	178 – 208	Up to 600 billion $	160 billion $	35 billion $

Use the information and your own knowledge to describe how tropical storms can affect the people and economy in any country you have studied. [6]

.....

.....

.....

.....

.....

.....

.....

.....

.....

.....

.....

.....

.....

.....

.....

Examiner only

(c) A number of factors affect the weather and climate of the UK. One example is altitude. Explain why different factors create the variations in weather and climate experienced within and around the British Isles. [8 + 4]

Marks for spelling, punctuation and the accurate use of grammar are allocated to this question.

8	4

4232 020009

Examiner only

Theme 9 – Living Things

3.

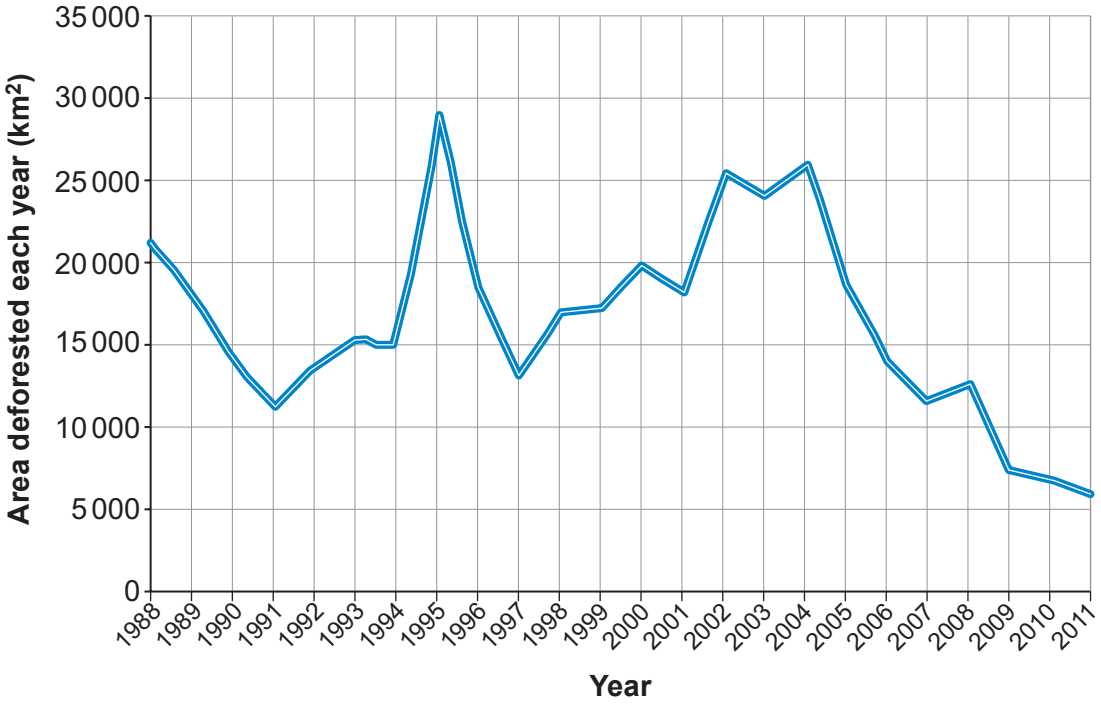

(a) Study the graph below which shows the rate of deforestation in the Brazilian Amazon tropical rainforest between 1988 and 2011.

Deforestation in the Brazilian Amazon, 1988-2011 (km^2)

(i) Use the information from the graph to describe the trend in deforestation between 1997 and 2011. [2]

.....

.....

Examiner only

(ii)

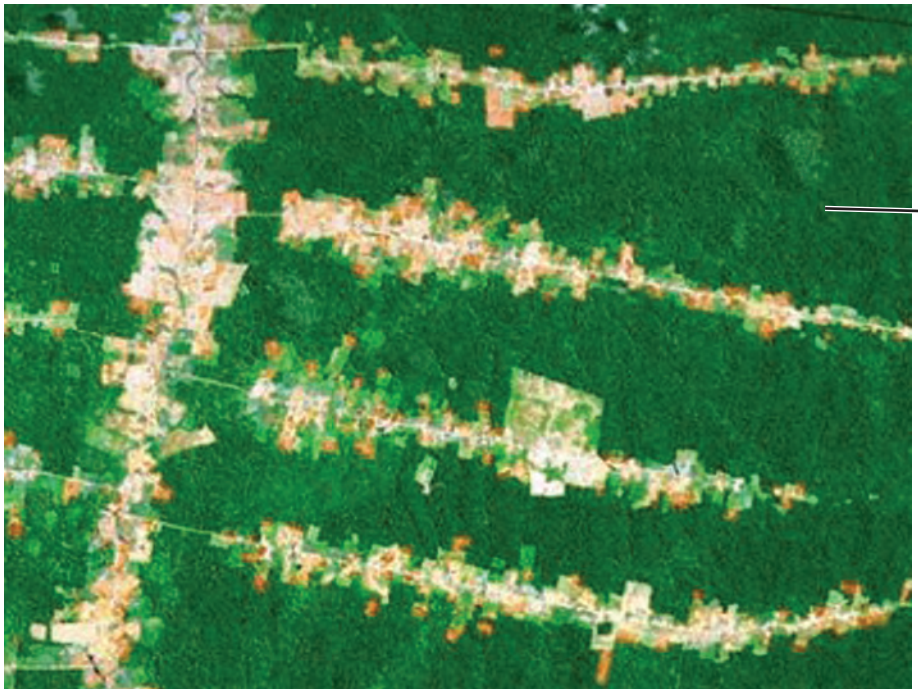

Annotate the satellite image below. Give **two** ways that people are using this ecosystem. Suggest how these uses may affect the ecosystem. [4]

The dark green shows areas of undamaged tropical rainforest

4232 020011

Examiner only

(b)

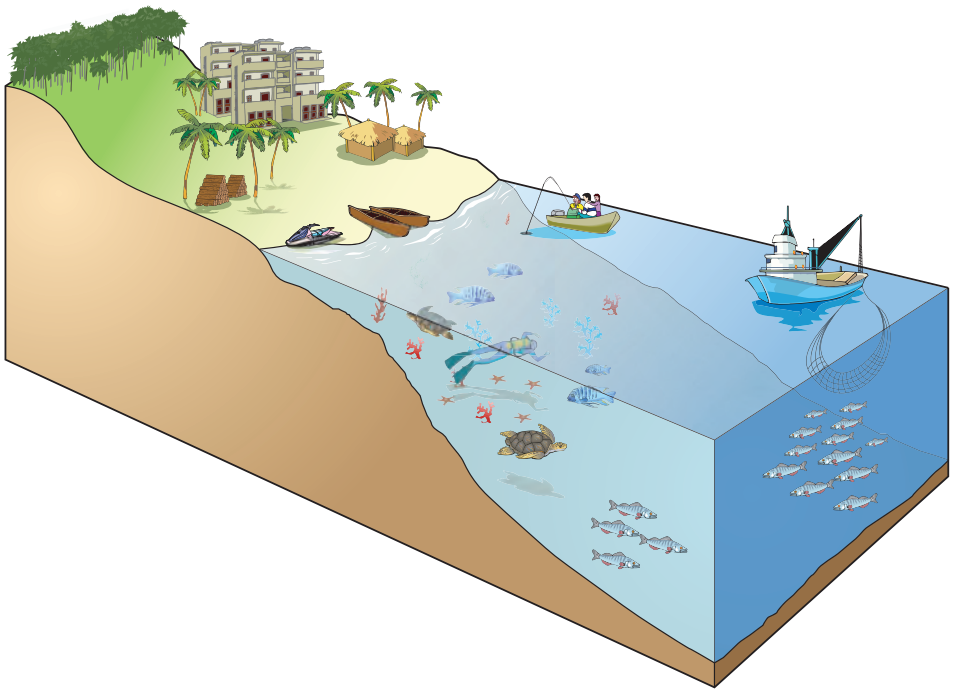

The diagram below shows how people may use coastal ecosystems.

Describe the **local** consequences of the unsustainable use of an ecosystem on people and the environment. You may refer to any ecosystem you have studied. [6]

.....

.....

.....

.....

.....

.....

.....

.....

.....

.....

.....

.....

.....

.....

.....

Examiner only

(c)

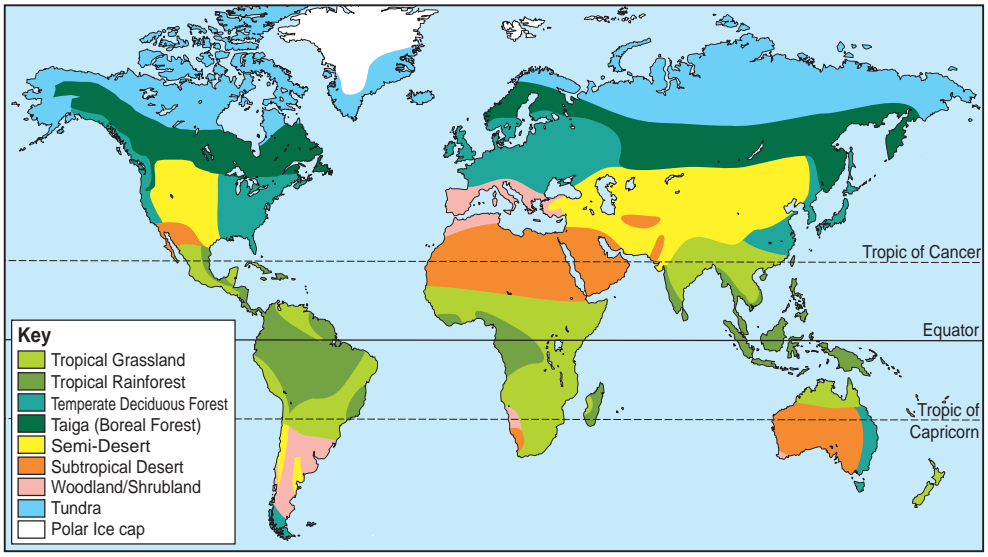

Study the map below which shows the global distribution of different ecosystems.

Global distribution of different ecosystems

Describe how the physical environment interacts with living things to produce **different** ecosystems. [8 + 4]

Marks for spelling, punctuation and the accurate use of grammar are allocated to this question.

8	4

4232 020013

.....

.....

.....

.....

.....

.....

.....

.....

.....

.....

.....

.....

Examiner only

BLANK PAGE

© WJEC CBAC Ltd.

Examiner only

SECTION B – HUMAN OPTIONS

Answer at least **one** *question from this section, but no more than* **two**.

Theme 10 – Tourism

4.

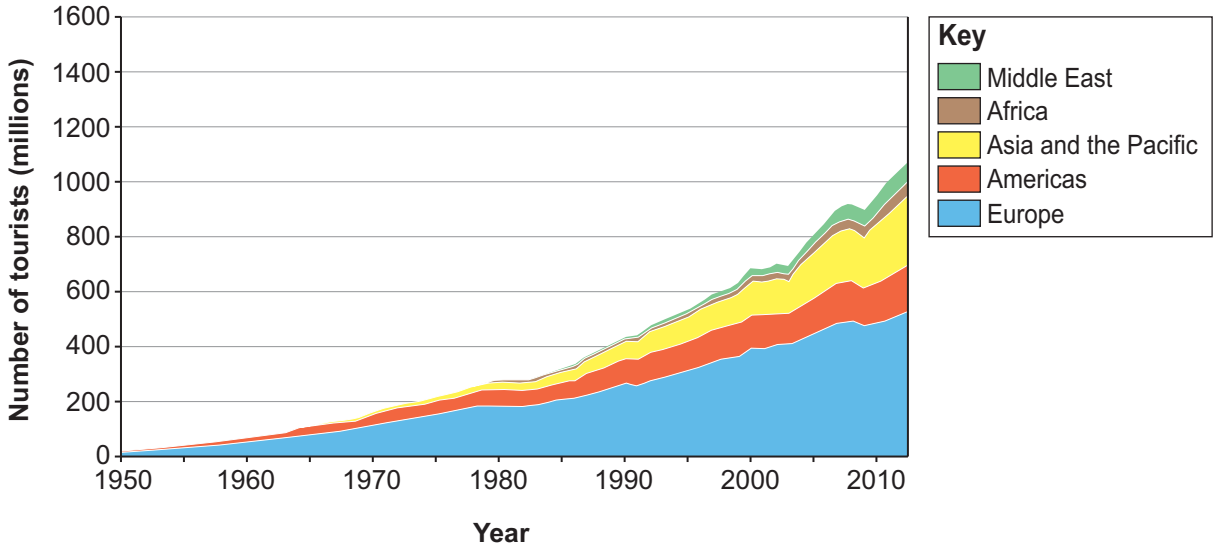

(a) Study the graph below.

The number of tourists visiting different parts of the world (millions)

(i) Describe how the overall trend in tourist arrivals is changing over time. [2]

.....

.....

Examiner only

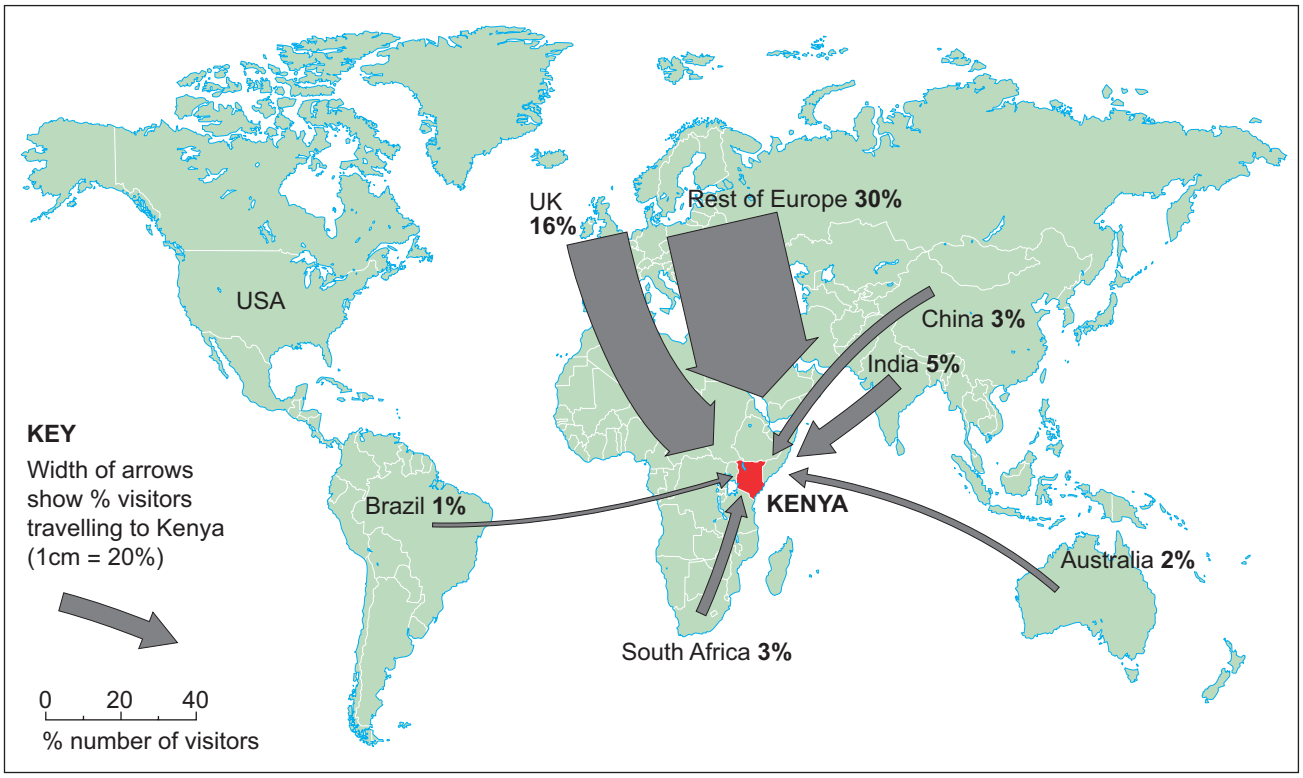

Origin of tourists visiting Kenya in 2010

(ii) In 2010, 10% of visitors to Kenya came from the USA.
Add an arrow to the map to show visitors from the USA.
Describe the pattern shown on your completed map. [4]

.....

.....

.....

.....

.....

.....

.....

.....

Examiner only

(b) Explain why attracting large numbers of tourists to sporting events like the Olympic Games or the Football World Cup can have a positive impact on the host country. [6]

.....

.....

.....

.....

.....

.....

.....

.....

.....

.....

.....

.....

.....

.....

.....

Examiner only

(c) Describe how different physical and human factors lead to different forms of tourist development.
Use named places to help your answer. [8 + 4]

Marks for spelling, punctuation and the accurate use of grammar are allocated to this question.

8	4

Examiner only

Theme 11 – Retail and Urban Change

5.

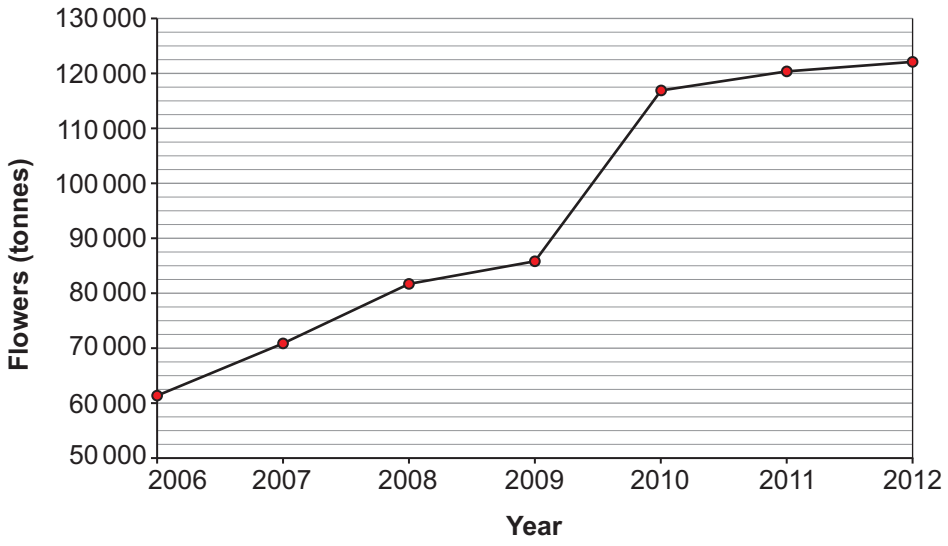

Figures in tonnes

(a) Study the graph below.

Export of flowers from Kenya (by weight)

(i) Describe the trend in the export of flowers from Kenya between 2006 and 2012. [2]

.....

.....

Examiner only

(ii) Kenya, an economically developing country, supplies flowers for retail in the UK. Annotate the photographs below to show the impacts on people in Kenya. [4]

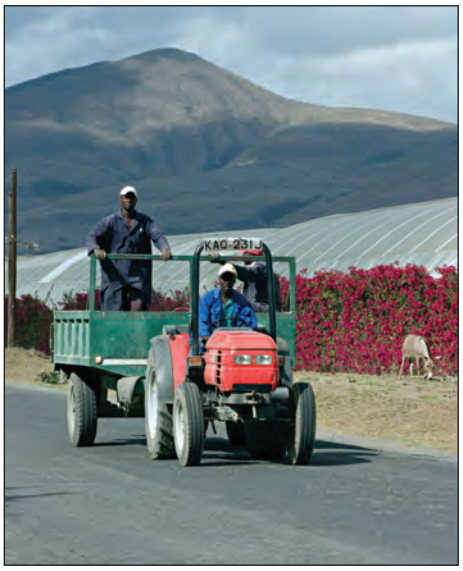

© George Philpas / Alamy

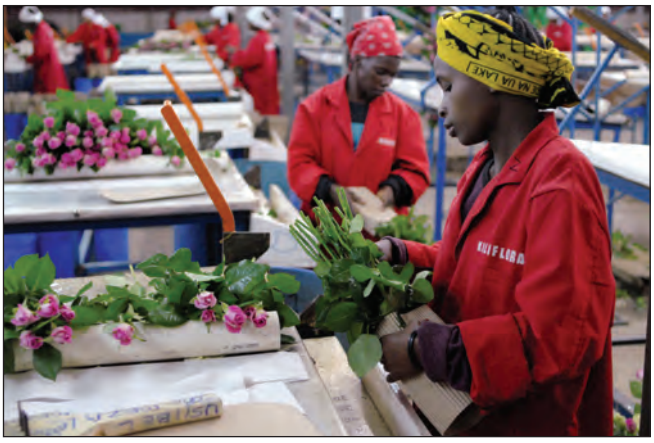

© Joerg Boethling / Alamy

Examiner only

(b)

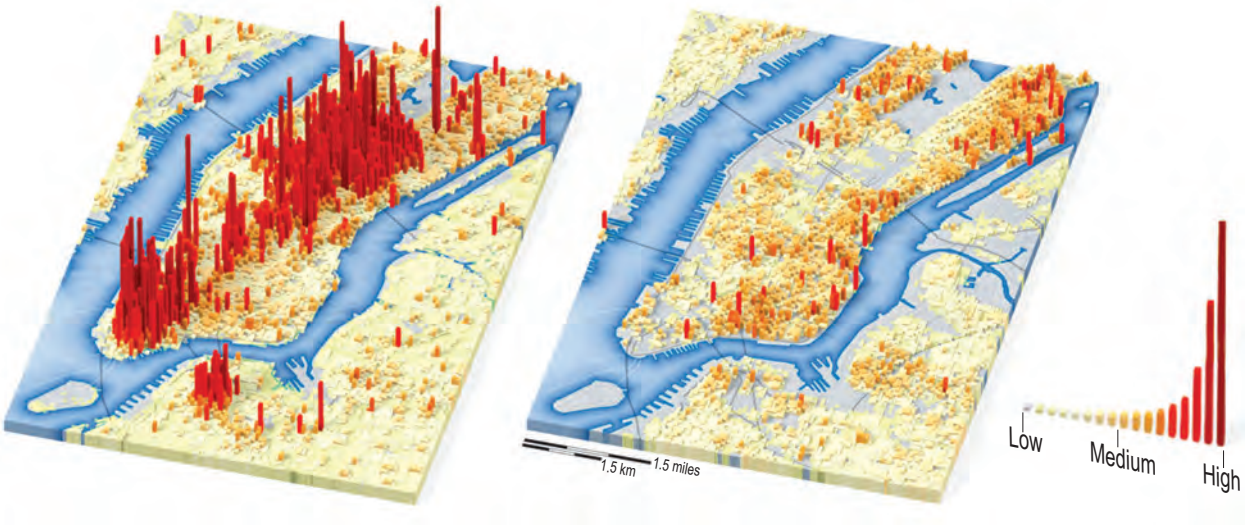

Study the information below.

Maps showing how the population of a city changes by day and night.

Daytime Population **Night time Population**

Use the information and your own knowledge to describe how daily changes in population can have advantages **and** disadvantages for people who live or work in a city. [6]

.....

.....

.....

.....

.....

.....

.....

.....

.....

.....

.....

.....

.....

.....

.....

Examiner only

(c) Retailing is changing fast and UK consumers now have a lot of choice. For example, consumers can buy fresh vegetables that have been grown all over the world.
Explain why these changes are having an impact on the environment.
Use one or more examples to support your answer. [8 + 4]

Marks for spelling, punctuation and the accurate use of grammar are allocated to this question.

8	4

Examiner only

Theme 12 – Economic Change and Wales

6. *(a)* Study the table below.

Coal output in England and Wales

		Million tonnes		
		2009	2010	2011
Deep mined	England	7.4	7.3	7.2
	Wales	0.1	0.1	0.1
Surface mining	England	2.1	2.7	2.9
	Wales	1.6	1.7	2.1

(i) Describe the trend in coal output between 2009 and 2011.

[2]

.....

.....

Examiner only

(ii)

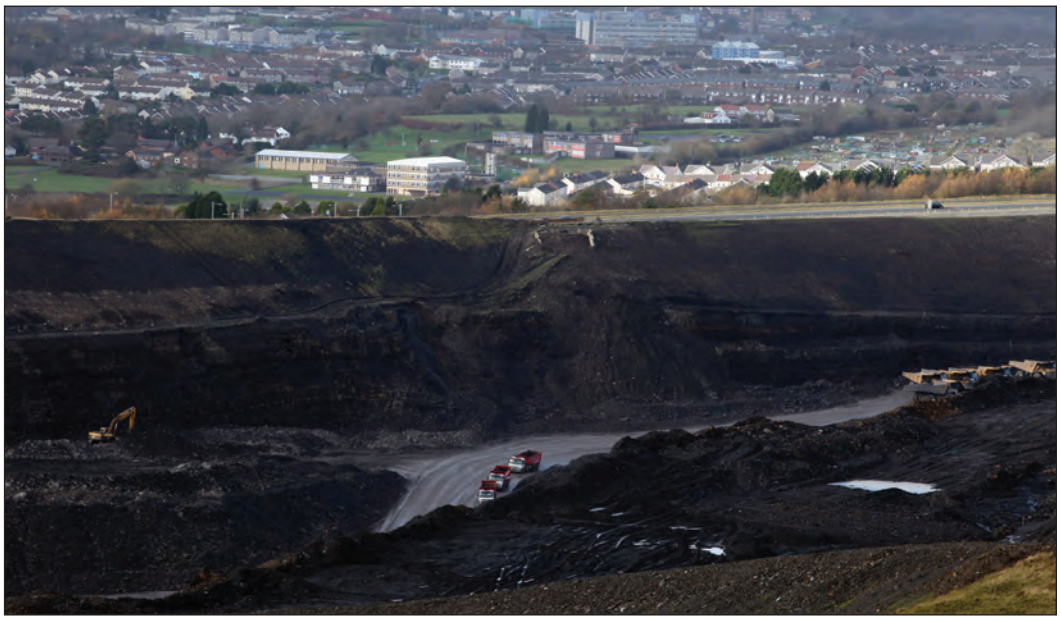

Annotate the photograph to describe the possible social and environmental impacts of surface coal mining in Wales. [4]

© Getty Images

Examiner only

(b)

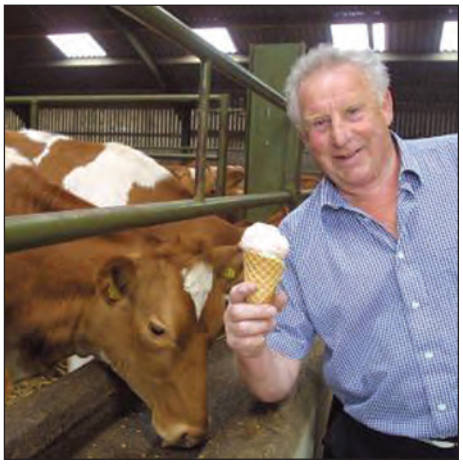

Study the photograph and text below.

£20,000 grants for farm diversification projects in Powys

A dairy farmer has used a grant to produce ice-cream

Describe how traditional patterns of work are changing for many farmers in Wales. [6]

.....

.....

.....

.....

.....

.....

.....

.....

.....

.....

.....

.....

.....

.....

.....

Examiner only

(c) Explain why secondary employment is mostly located in North East Wales and along the M4 corridor in South Wales.
Use one or more examples to support your answer. [8 + 4]

Marks for spelling, punctuation and the accurate use of grammar are allocated to this question.

8	4

END OF PAPER

Examiner only

For continuation only.

Examiner only

For continuation only.

BLANK PAGE

BLANK PAGE